Find the values of **y** and **z**. For each question, give the reason(s).

1

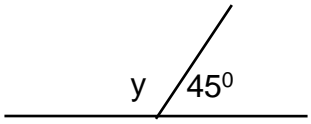

2

3

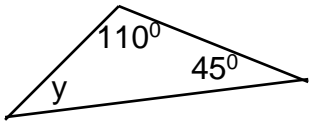

4

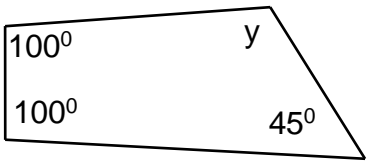

5

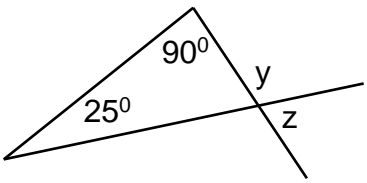

6

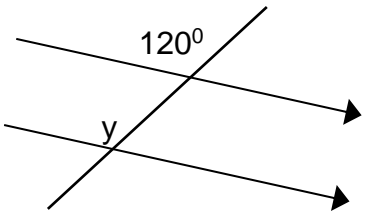

7

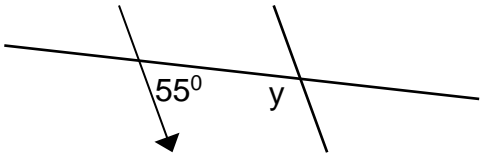

8

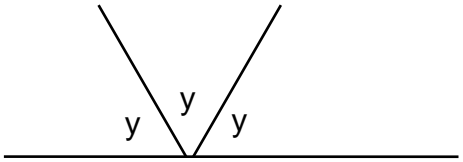

9

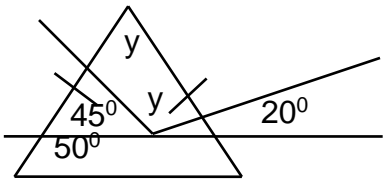

10

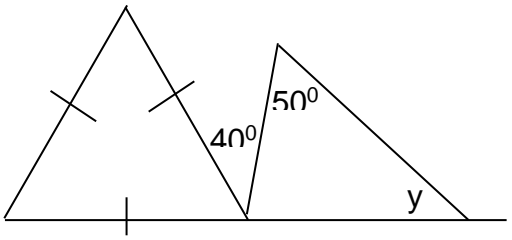

11

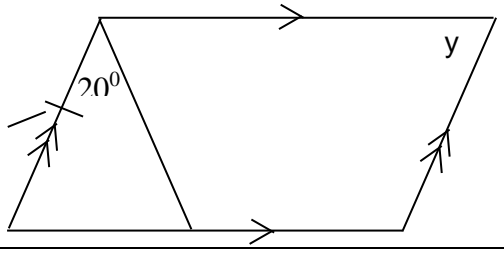

12

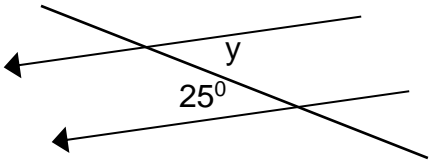

13

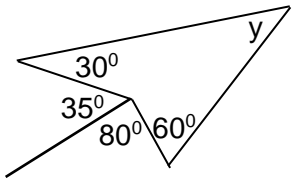

14

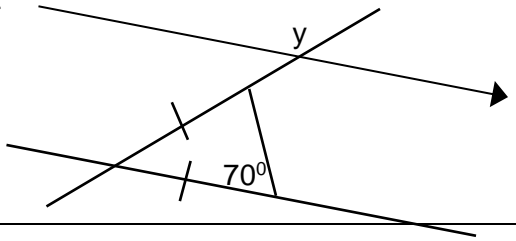